Analysis of Structures

Contents

- Introduction（绪论）
- Definition of a Truss（桁架）
- Simple Trusses（简单桁架）
- Analysis of Trusses by the Method of Joints（由节点法分析桁架）
- Zero-force Members（零力杆）
- Analysis of Trusses by the Method of Sections（由截面法分析桁架）
- Analysis of Frames（刚架分析）

Introduction

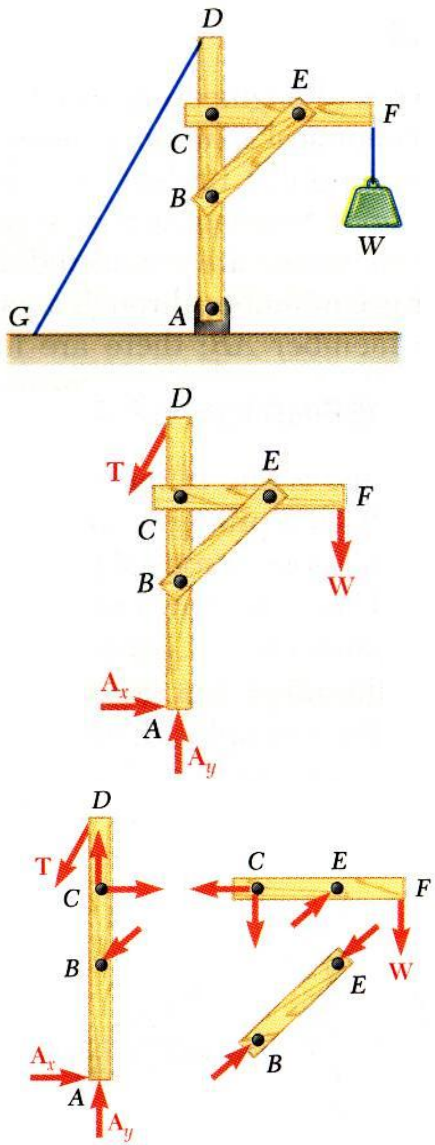

- For the equilibrium of structures made of several connected parts, the *internal forces* as well the *external forces* are considered.

- In the interaction between connected parts, Newton's 3rd Law states that the *forces of action and reaction* between bodies in contact have the same magnitude, same line of action, and opposite sense.

- Three categories of engineering structures are considered:
  - *a) Frames*: contain at least one one multi-force member, i.e., member acted upon by 3 or more forces.
  - *b) Trusses*: formed from *two-force members*, i.e., straight members with end point connections
  - *c) Machines*: structures containing moving parts designed to transmit and modify forces.

Definition of a Truss

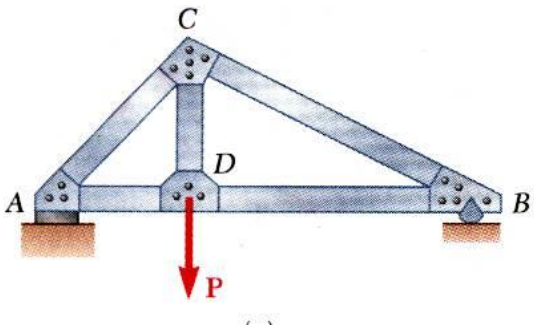

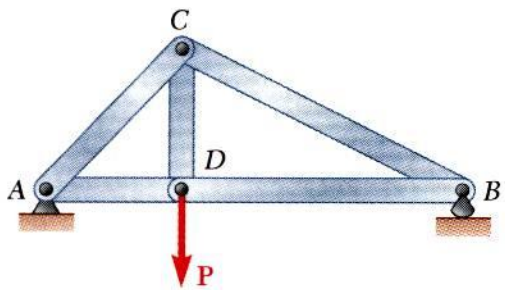

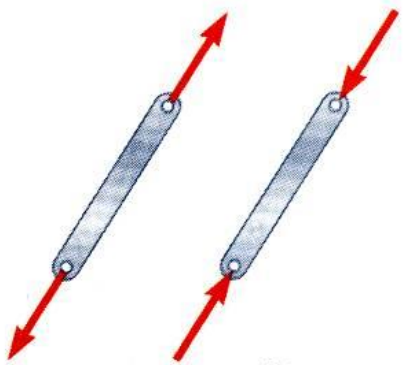

- A truss consists of straight members connected at joints. No member is continuous through a joint.
- Most structures are made of several trusses joined together to form a space framework. Each truss carries those loads which act in its plane and may be treated as a two-dimensional structure.
- Bolted or welded connections are assumed to be pinned together. Forces acting at the member ends reduce to a single force and no couple. Only *two-force members* are considered.
- When forces tend to pull the member apart, it is in *tension*. When the forces tend to compress the member, it is in *compression*.

Simple Trusses

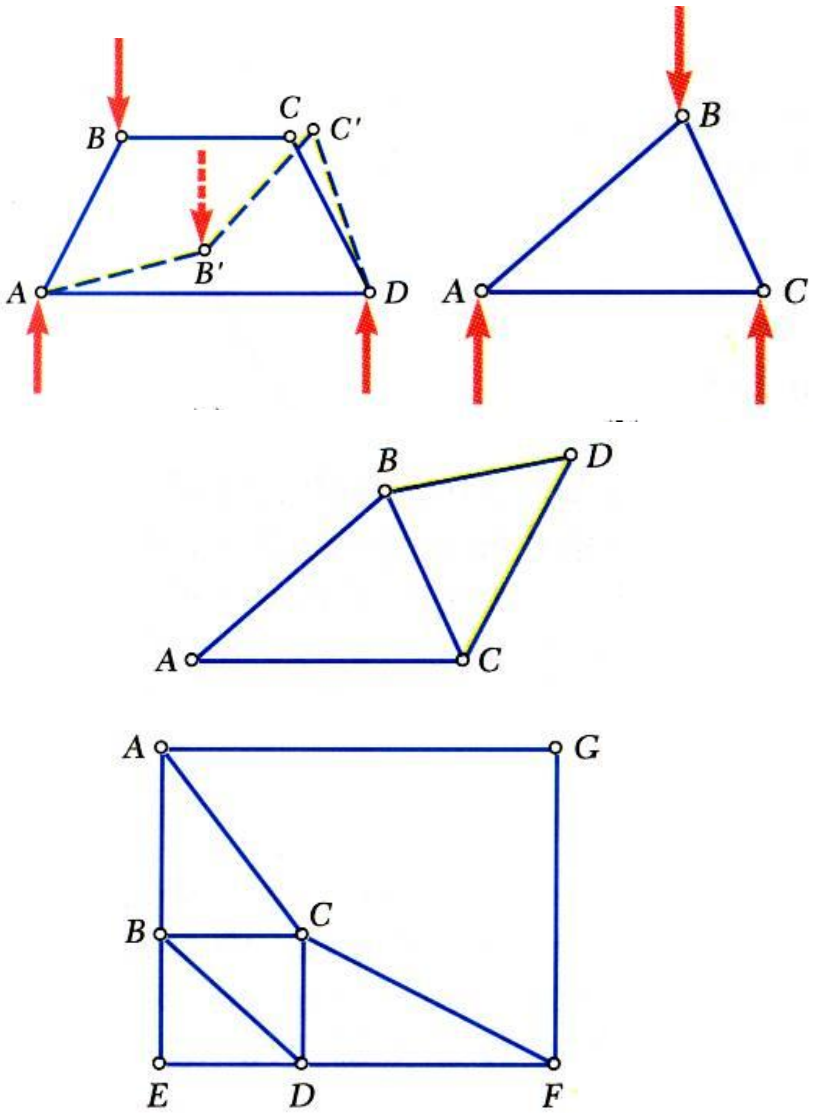

- A *rigid truss* will not collapse under the application of a load.
- A *simple truss* is constructed by successively adding two members and one connection to the basic triangular truss.
- In a simple truss, $m = 2n - 3$ where m is the total number of members and n is the number of joints.

Analysis of Trusses by the Method of Joints

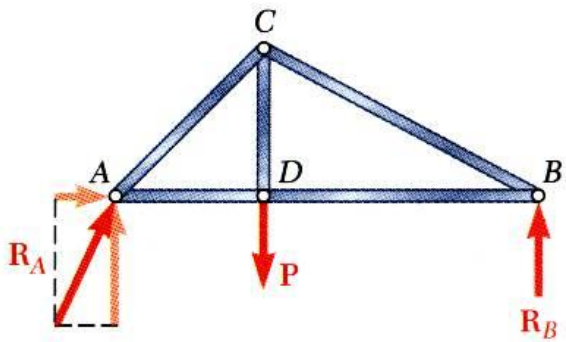

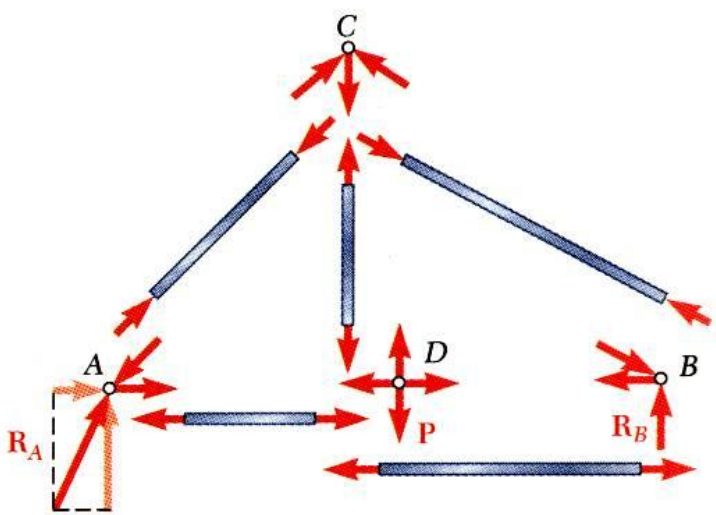

- Dismember the truss and create a freebody diagram for each member and pin.
- The two forces exerted on each member are equal, have the same line of action, and opposite sense.
- Forces exerted by a member on the pins or joints at its ends are directed along the member and equal and opposite.
- Conditions of equilibrium on the pins provide $2n$ equations for $2n$ unknowns. For a simple truss, $2n = m + 3$. May solve for m member forces and 3 reaction forces at the supports.
- Conditions for equilibrium for the entire truss provide 3 additional equations which are not independent of the pin equations.

Zero-force Members

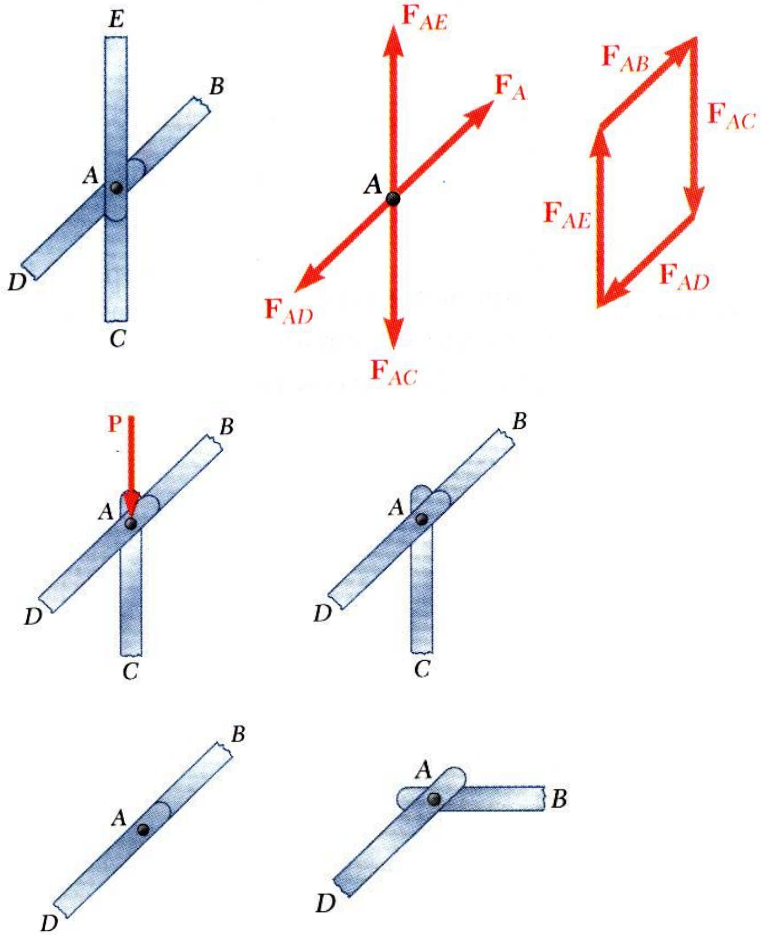

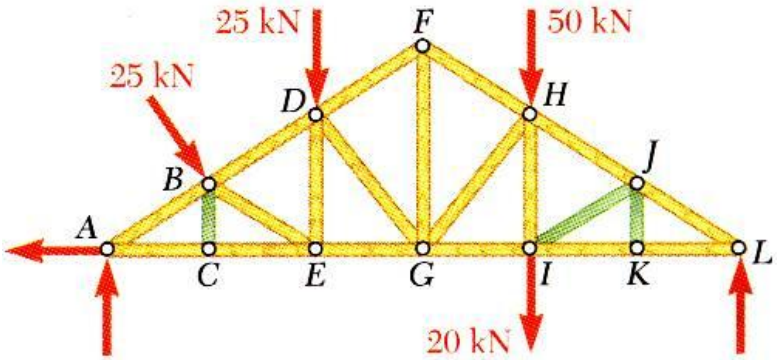

- Forces in opposite members intersecting in two straight lines at a joint are equal.
- The forces in two opposite members are equal when a load is aligned with a third member. The third member force is equal to the load (including zero load).
- The forces in two members connected at a joint are equal if the members are aligned and zero otherwise.
- Recognition of joints under special loading conditions simplifies a truss analysis.

Sample Problem

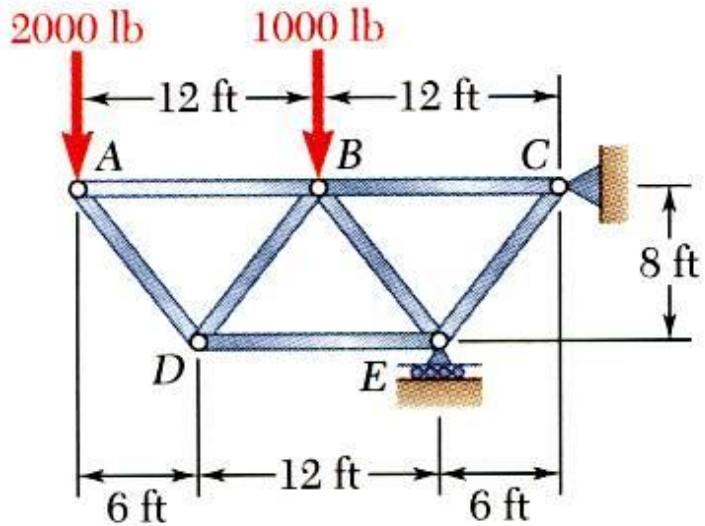

Using the method of joints, determine the force in each member of the truss.

SOLUTION:

- Based on a free-body diagram of the entire truss, solve the 3 equilibrium equations for the reactions at *E* and *C*.
- Joint *A* is subjected to only two unknown member forces. Determine these from the joint equilibrium requirements.
- In succession, determine unknown member forces at joints *D*, *B*, and *E* from joint equilibrium requirements.
- All member forces and support reactions are known at joint *C*. However, the joint equilibrium requirements may be applied to check the results.

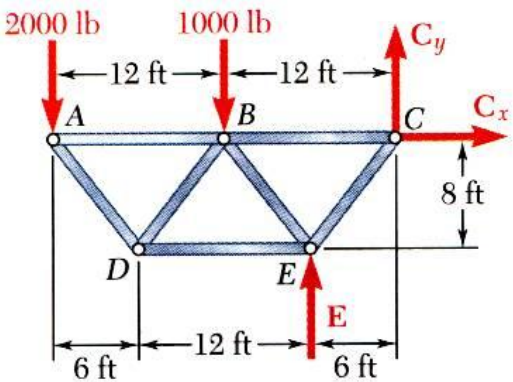

SOLUTION:

- Based on a free-body diagram of the entire truss, solve the 3 equilibrium equations for the reactions at *E* and *C*.

$$\sum M_C = 0$$
$$= (2000\,\text{lb})(24\,\text{ft}) + (1000\,\text{lb})(12\,\text{ft}) - E(6\,\text{ft})$$

$$\boxed{E = 10{,}000\,\text{lb}\uparrow}$$

$$\sum F_x = 0 = C_x \qquad \boxed{C_x = 0}$$

$$\sum F_y = 0 = -2000\,\text{lb} - 1000\,\text{lb} + 10{,}000\,\text{lb} + C_y$$

$$\boxed{C_y = 7000\,\text{lb}\downarrow}$$

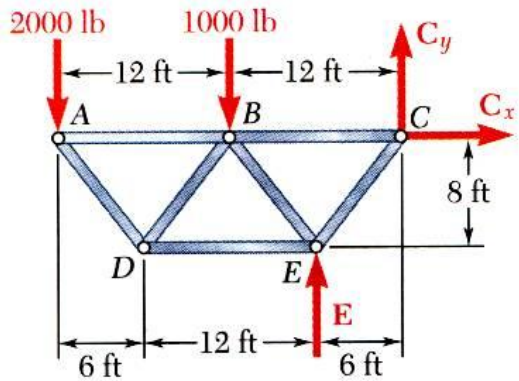

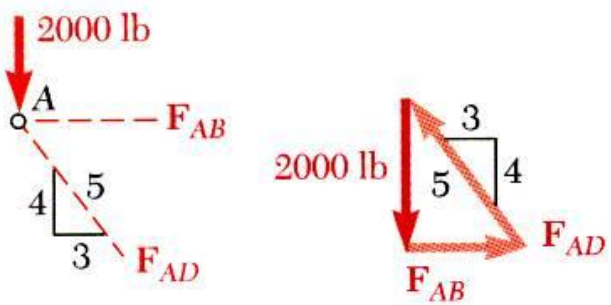

- Joint A is subjected to only two unknown member forces. Determine these from the joint equilibrium requirements.

$$\frac{2000\,\text{lb}}{4} = \frac{F_{AB}}{3} = \frac{F_{AD}}{5}$$

$$\boxed{\begin{aligned} F_{AB} &= 1500\,\text{lb}\ T \\ F_{AD} &= 2500\,\text{lb}\ C \end{aligned}}$$

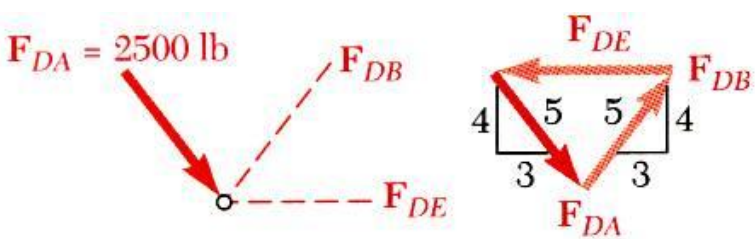

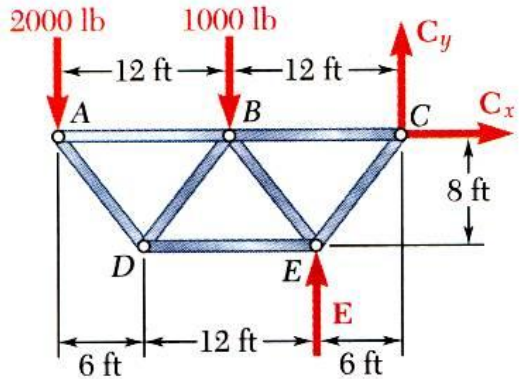

- There are now only two unknown member forces at joint D.

$$F_{DB} = F_{DA}$$

$$F_{DE} = 2\left(\tfrac{3}{5}\right)F_{DA}$$

$$\boxed{\begin{aligned} F_{DB} &= 2500\,\text{lb}\ T \\ F_{DE} &= 3000\,\text{lb}\ C \end{aligned}}$$

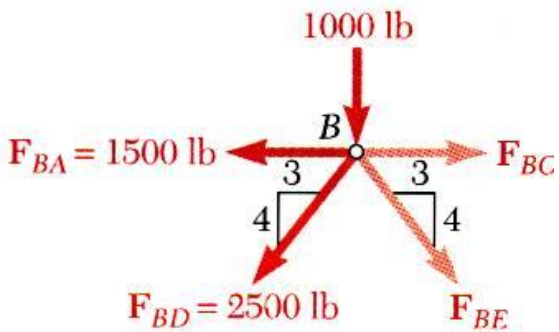

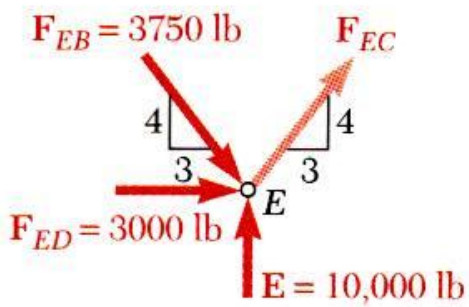

- There are now only two unknown member forces at joint B. Assume both are in tension.

$$\sum F_y = 0 = -1000 - \tfrac{4}{5}(2500) - \tfrac{4}{5} F_{BE}$$

$$F_{BE} = -3750 \text{ lb} \qquad \boxed{F_{BE} = 3750 \text{ lb } C}$$

$$\sum F_x = 0 = F_{BC} - 1500 - \tfrac{3}{5}(2500) - \tfrac{3}{5}(3750)$$

$$F_{BC} = +5250 \text{ lb} \qquad \boxed{F_{BC} = 5250 \text{ lb } T}$$

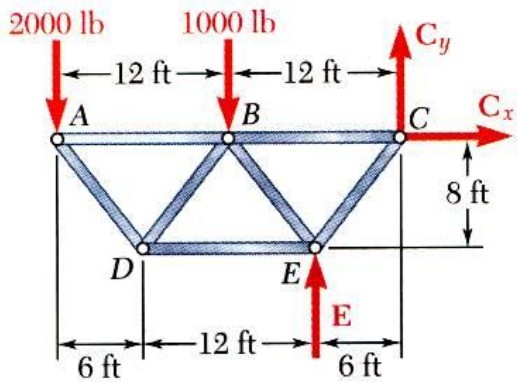

- There is one unknown member force at joint *E*. Assume the member is in tension.

$$\sum F_x = 0 = \tfrac{3}{5} F_{EC} + 3000 + \tfrac{3}{5}(3750)$$

$$F_{EC} = -8750 \text{ lb} \qquad \boxed{F_{EC} = 8750 \text{ lb } C}$$

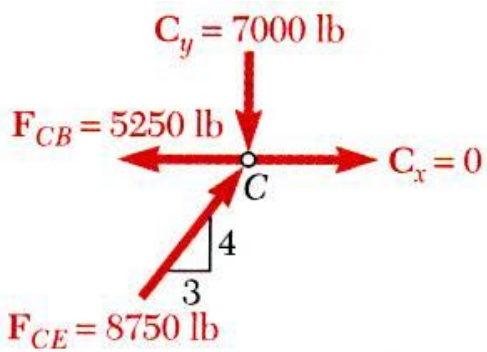

- All member forces and support reactions are known at joint *C*. However, the joint equilibrium requirements may be applied to check the results.

$$\sum F_x = -5250 + \tfrac{3}{5}(8750) = 0 \quad (\text{checks})$$

$$\sum F_y = -7000 + \tfrac{4}{5}(8750) = 0 \quad (\text{checks})$$

Analysis of Trusses by the Method of Sections

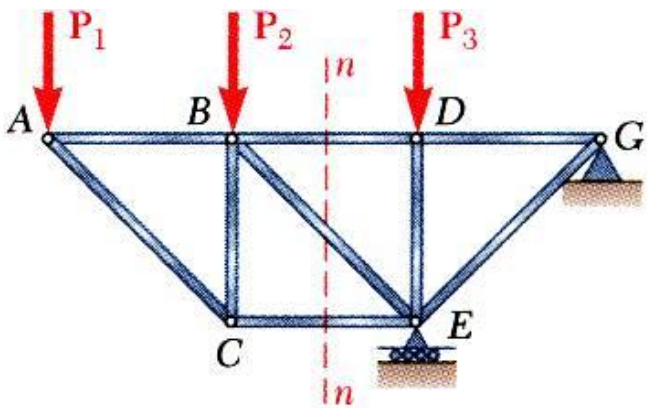

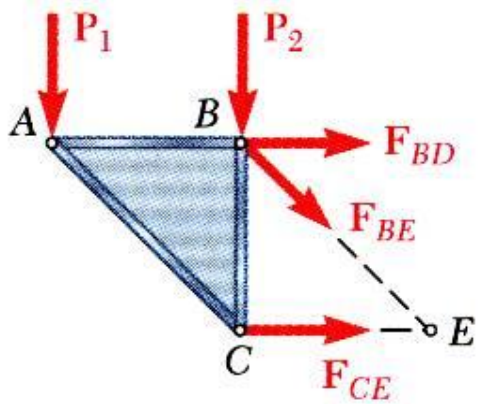

- When the force in only one member or the forces in a very few members are desired, the *method of sections* works well.
- To determine the force in member *BD, pass a section* through the truss as shown and create a free body diagram for the left side.
- With only three members cut by the section, the equations for static equilibrium may be applied to determine the unknown member forces, including F_{BD}.

Sample Problem

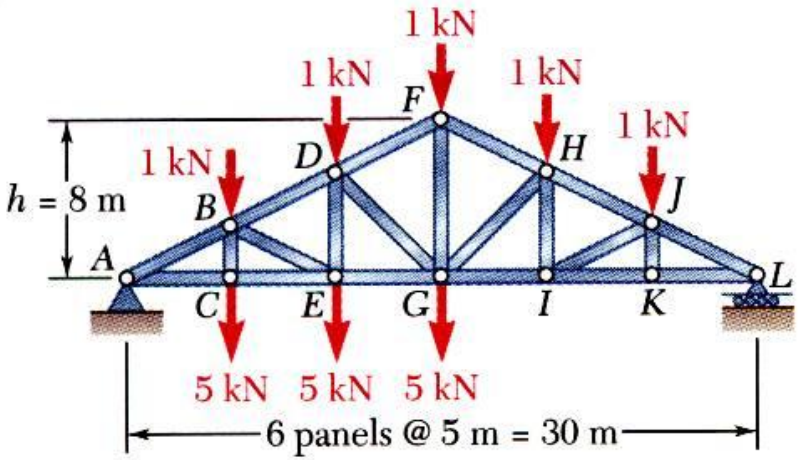

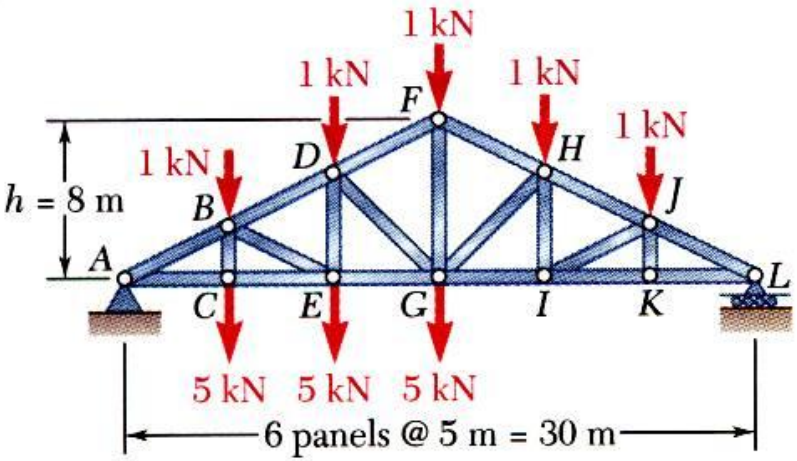

Determine the force in members *FH*, *GH*, and *GI*.

SOLUTION:

- Take the entire truss as a free body. Apply the conditions for static equilibrium to solve for the reactions at *A* and *L*.
- Pass a section through members *FH*, *GH*, and *GI* and take the right-hand section as a free body.
- Apply the conditions for static equilibrium to determine the desired member forces.

SOLUTION:

- Take the entire truss as a free body. Apply the conditions for static equilibrium to solve for the reactions at A and L.

$$\sum M_A = 0 = -(5\text{ m})(6\text{ kN}) - (10\text{ m})(6\text{ kN}) - (15\text{ m})(6\text{ kN})$$
$$-(20\text{ m})(1\text{ kN}) - (25\text{ m})(1\text{ kN}) + (30\text{ m})L$$

$$L = 7.5\text{ kN} \uparrow$$

$$\sum F_y = 0 = -20\text{ kN} + L + A$$

$$A = 12.5\text{ kN} \uparrow$$

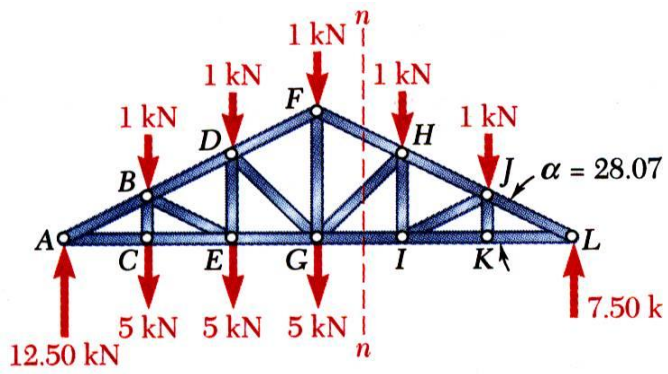

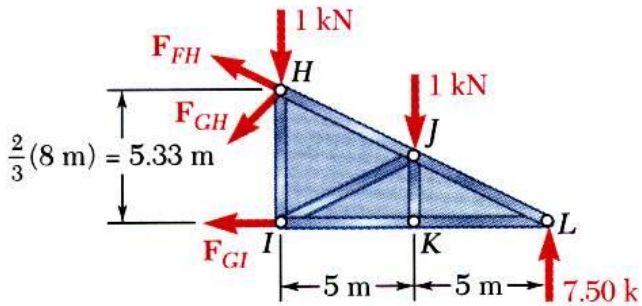

- Pass a section through members *FH*, *GH*, and *GI* and take the right-hand section as a free body.

- Apply the conditions for static equilibrium to determine the desired member forces.

$$\sum M_H = 0$$

$$(7.50\,\text{kN})(10\,\text{m}) - (1\,\text{kN})(5\,\text{m}) - F_{GI}(5.33\,\text{m}) = 0$$

$$F_{GI} = +13.13\,\text{kN}$$

$$\boxed{F_{GI} = 13.13\,\text{kN}\ \ T}$$

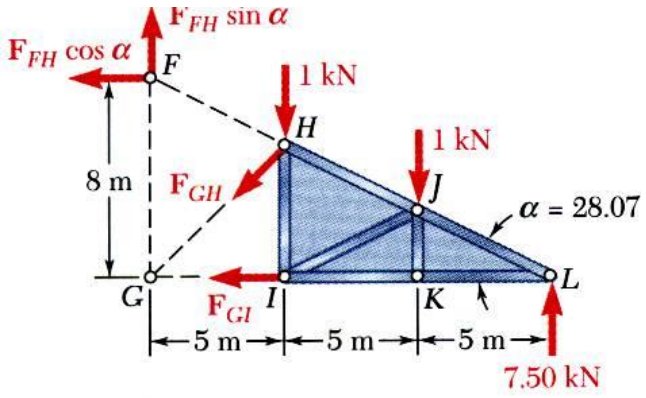

$$\tan\alpha = \frac{FG}{GL} = \frac{8\text{ m}}{15\text{ m}} = 0.5333 \qquad \alpha = 28.07°$$

$$\sum M_G = 0$$

$$(7.5\text{ kN})(15\text{ m}) - (1\text{ kN})(10\text{ m}) - (1\text{ kN})(5\text{ m})$$

$$+(F_{FH}\cos\alpha)(8\text{ m}) = 0$$

$$F_{FH} = -13.82\text{ kN}$$

$$\boxed{F_{FH} = 13.82\text{ kN}\ \ C}$$

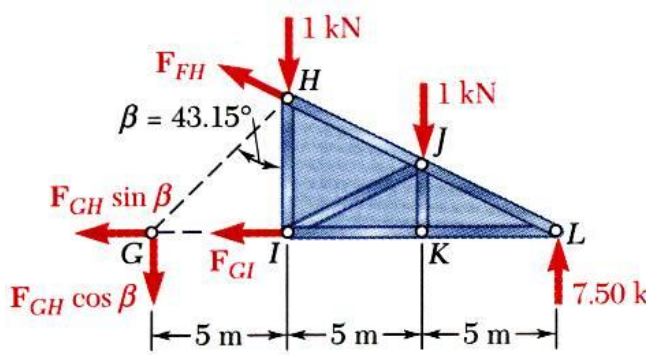

$$\tan\beta = \frac{GI}{HI} = \frac{5\text{ m}}{\frac{2}{3}(8\text{ m})} = 0.9375 \qquad \beta = 43.15°$$

$$\sum M_L = 0$$

$$(1\text{ kN})(10\text{ m}) + (1\text{ kN})(5\text{ m}) + (F_{GH}\cos\beta)(15\text{ m}) = 0$$

$$F_{GH} = -1.371\text{ kN}$$

$$\boxed{F_{GH} = 1.371\text{ kN}\ \ C}$$

Analysis of Frames

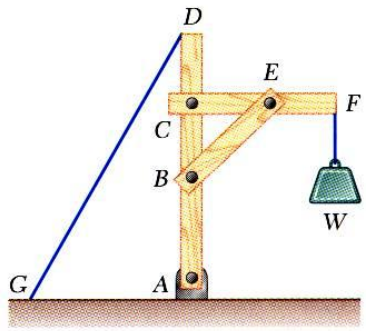

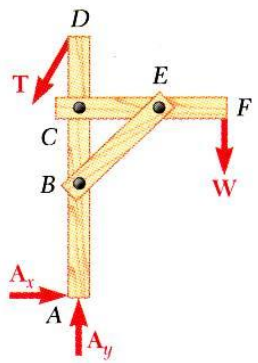

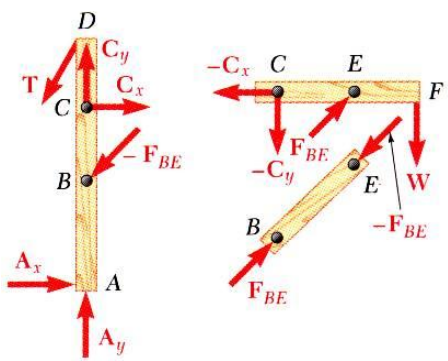

- *Frames* and *machines* are structures with at least one *multiforce* member. Frames are designed to support loads and are usually stationary. Machines contain moving parts and are designed to transmit and modify forces.
- A free body diagram of the complete frame is used to determine the external forces acting on the frame.
- Internal forces are determined by dismembering the frame and creating free-body diagrams for each component.
- Forces on two force members have known lines of action but unknown magnitude and sense.
- Forces on multiforce members have unknown magnitude and line of action. They must be represented with two unknown components.
- Forces between connected components are equal, have the same line of action, and opposite sense.

Sample Problem

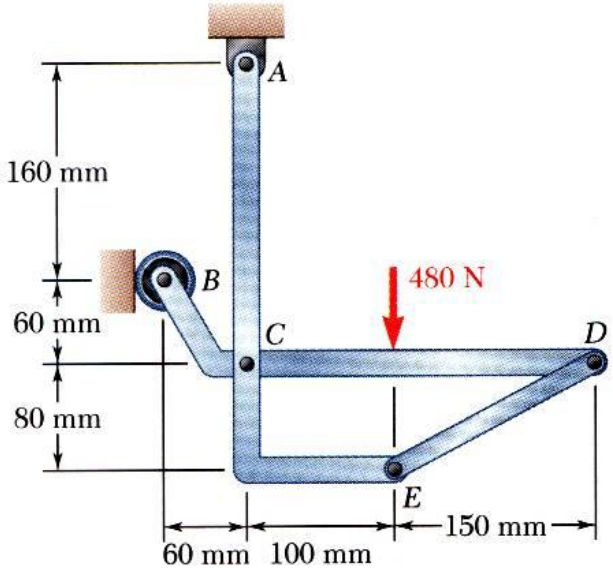

Members *ACE* and *BCD* are connected by a pin at *C* and by the link *DE*. For the loading shown, determine the force in link *DE* and the components of the force exerted at *C* on member *BCD*.

SOLUTION:

- Create a free-body diagram for the complete frame and solve for the support reactions.
- Define a free-body diagram for member *BCD*. The force exerted by the link *DE* has a known line of action but unknown magnitude. It is determined by summing moments about *C*.
- With the force on the link *DE* known, the sum of forces in the *x* and *y* directions may be used to find the force components at *C*.
- With member *ACE* as a free-body, check the solution by summing moments about *A*.

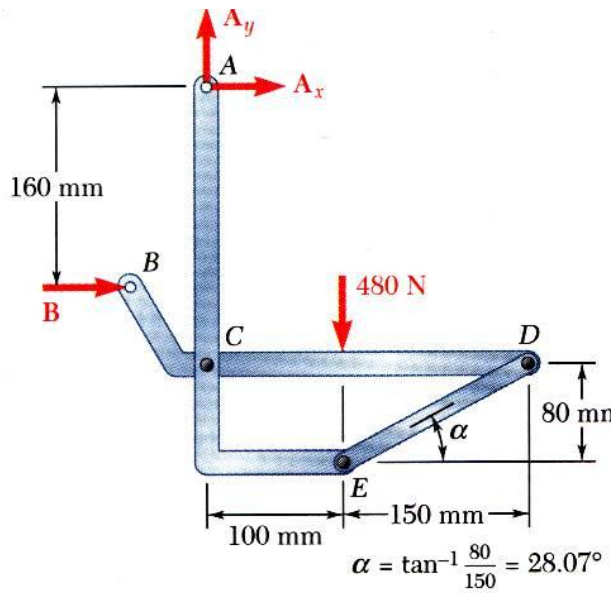

SOLUTION:

- Create a free-body diagram for the complete frame and solve for the support reactions.

$$\sum F_y = 0 = A_y - 480\text{ N}$$

$$\boxed{A_y = 480\text{ N} \uparrow}$$

$$\sum M_A = 0 = -(480\text{ N})(100\text{ mm}) + B(160\text{ mm})$$

$$\boxed{B = 300\text{ N} \rightarrow}$$

$$\sum F_x = 0 = B + A_x$$

$$\boxed{A_x = -300\text{ N} \leftarrow}$$

Note:

$$\alpha = \tan^{-1}\frac{80}{150} = 28.07°$$

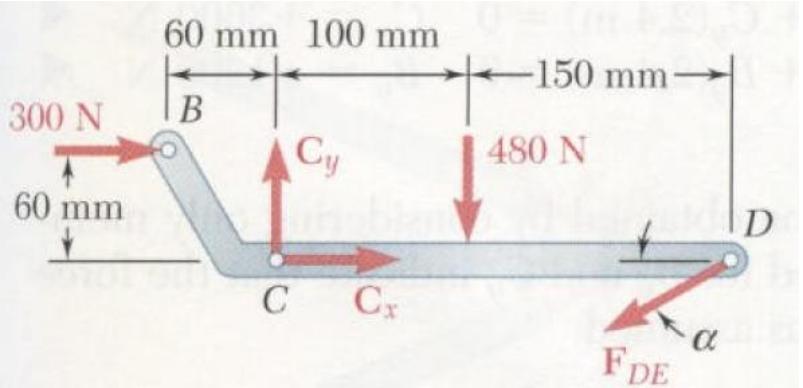

- Define a free-body diagram for member *BCD*. The force exerted by the link *DE* has a known line of action but unknown magnitude. It is determined by summing moments about *C*.

$$\sum M_C = 0 = (F_{DE}\sin\alpha)(250\text{ mm}) + (300\text{ N})(60\text{ mm}) + (480\text{ N})(100\text{ mm})$$

$$F_{DE} = -561\text{ N}$$

$$\boxed{F_{DE} = 561\text{ N}\ \ C}$$

- Sum of forces in the *x* and *y* directions may be used to find the force components at *C*.

$$\sum F_x = 0 = C_x - F_{DE}\cos\alpha + 300\text{ N}$$

$$0 = C_x - (-561\text{ N})\cos\alpha + 300\text{ N}$$

$$\boxed{C_x = -795\text{ N}}$$

$$\sum F_y = 0 = C_y - F_{DE}\sin\alpha - 480\text{ N}$$

$$0 = C_y - (-561\text{ N})\sin\alpha - 480\text{ N}$$

$$\boxed{C_y = 216\text{ N}}$$

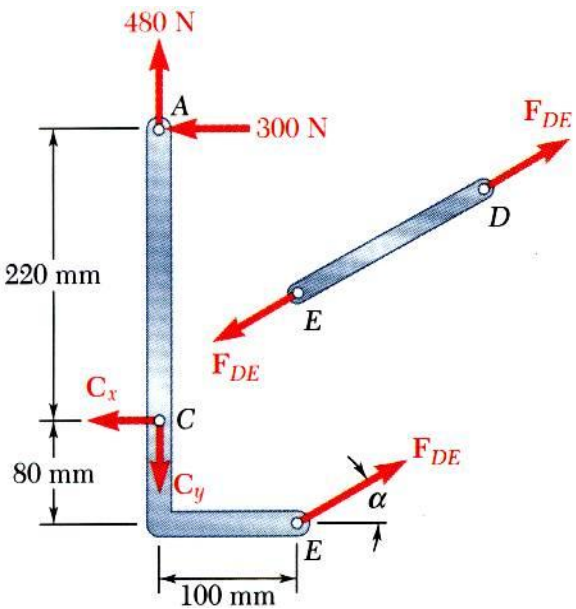

- With member *ACE* as a free-body, check the solution by summing moments about *A*.

$$\sum M_A = (F_{DE}\cos\alpha)(300\text{ mm}) + (F_{DE}\sin\alpha)(100\text{ mm}) - C_x(220\text{ mm})$$
$$= (-561\cos\alpha)(300\text{ mm}) + (-561\sin\alpha)(100\text{ mm}) - (-795)(220\text{ mm})$$
$$= -148440 - 26423 + 174900 = 37\text{ N}\cdot\text{mm} \approx 0$$

(checks)