1.

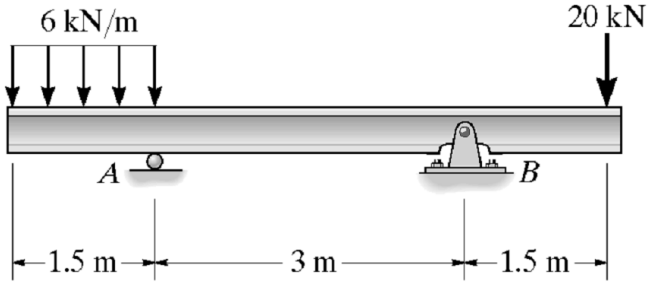

The beam is subjected to the load shown. Determine the equation of the elastic curve. *EI* is constant.

2.

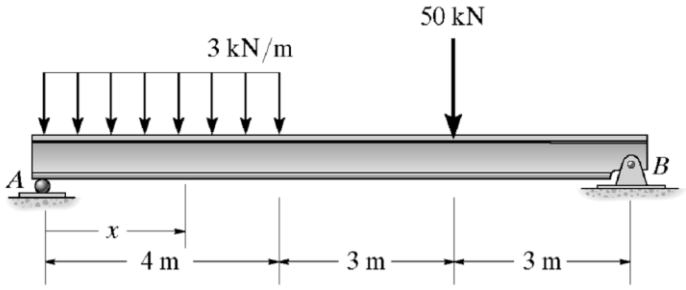

The beam is subjected to the load shown. Determine the displacement at $x = 7$ m and the slope at A. *EI* is constant.

3.

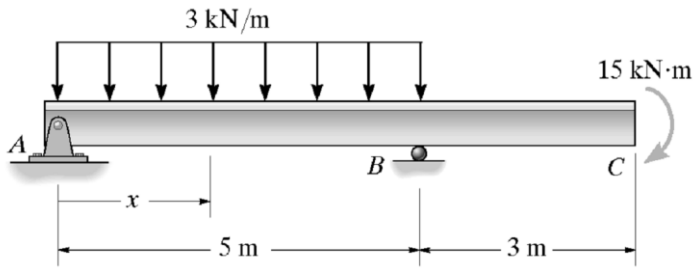

The beam is subjected to the load shown. Determine the equations of the slope and elastic curve. *EI* is constant.

4.

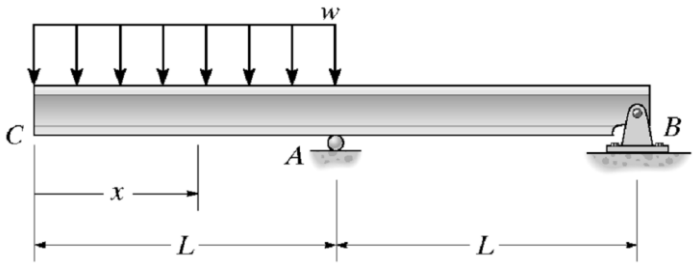

Determine the equation of the elastic curve. Specify the deflection at *C*. *EI* is constant.