1.

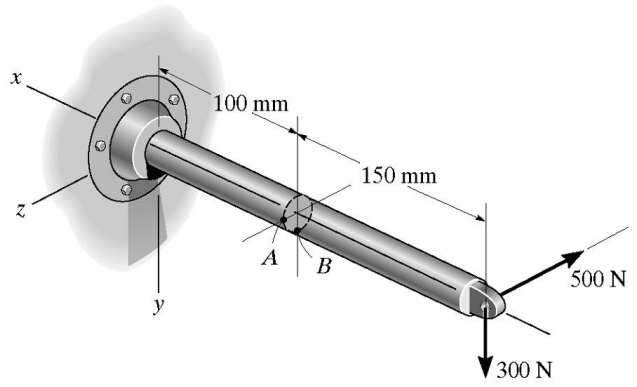

The bar has a diameter of 40 mm. If it is subjected to the two force components at its end as shown, determine the state of stress at point *A* and show the results on a differential volume element located at this point.

2.

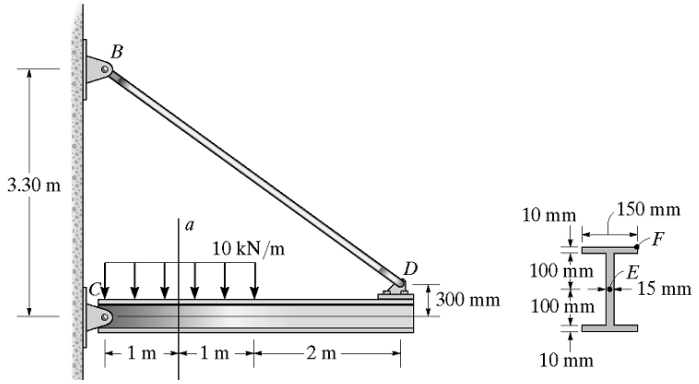

The beam supports the loading shown. Determine the state of stress at point *E* and *F* at section *a*-*a*, and represent the results on a differential volume element located at each of theses points.

3.

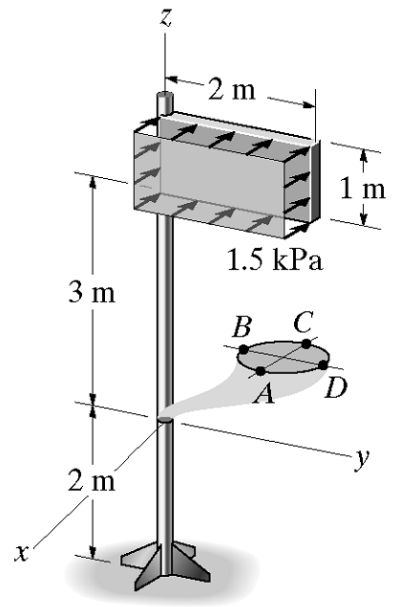

The sign plate is subjected to the uniform wind loading. Determine the stress components at points *A* and *B* on the 100-mm-diameter supporting post. Show the results on a volume element located at each of these points.

4.

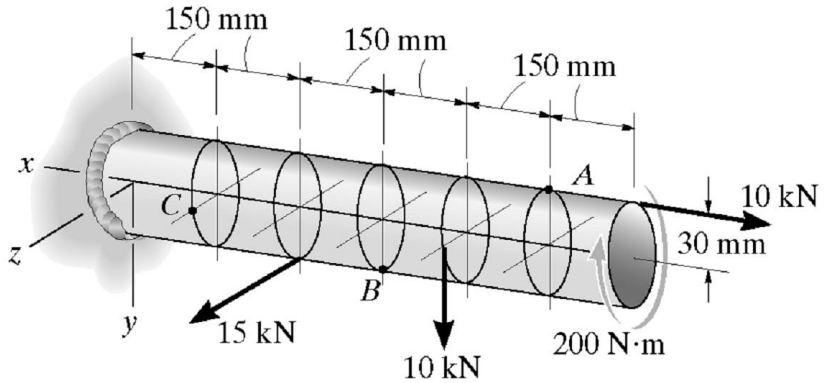

The solid rod is subjected the loading shown. Determine the state of stress at point *C*, and show the results on a differential volume element located at this point.